UNIVERSITY OF CAMBRIDGE INTERNATIONAL EXAMINATIONS
General Certificate of Education Ordinary Level

GEOGRAPHY **2217/23**

Paper 2 **May/June 2012**

INSERT

2 hours 15 minutes

READ THESE INSTRUCTIONS FIRST

This Insert contains Photograph A for Question 3, Fig. 10 for Question 7, and Figs 13 and 14 for Question 8.

The Insert is **not** required by the Examiner.

This document consists of **4** printed pages.

DC (NH/SW) 47720/4
© UCLES 2012

UNIVERSITY of CAMBRIDGE
International Examinations

https://xtremepape.rs/

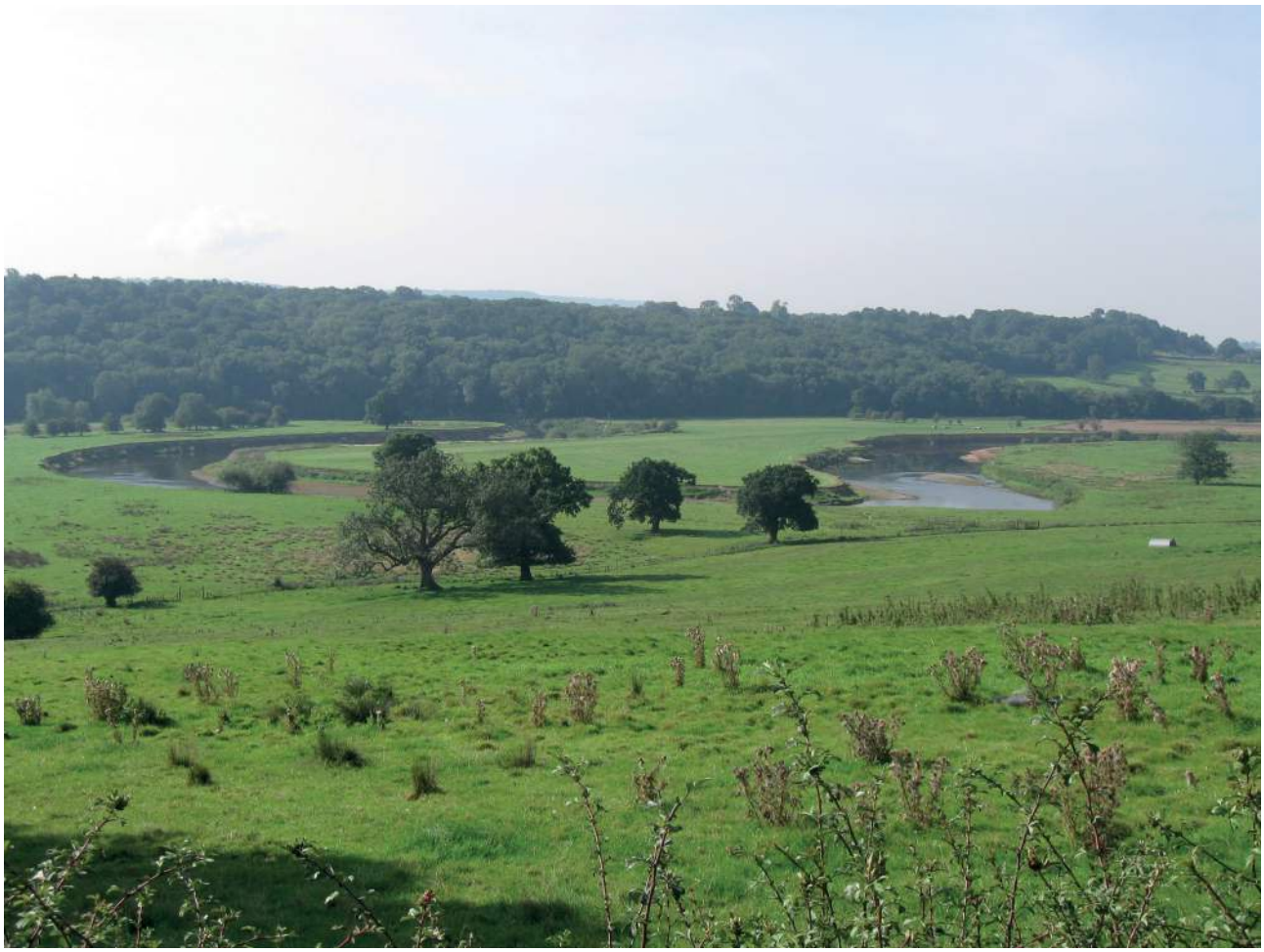

Photograph A for Question 3

© UCLES 2012

https://xtremepape.rs/

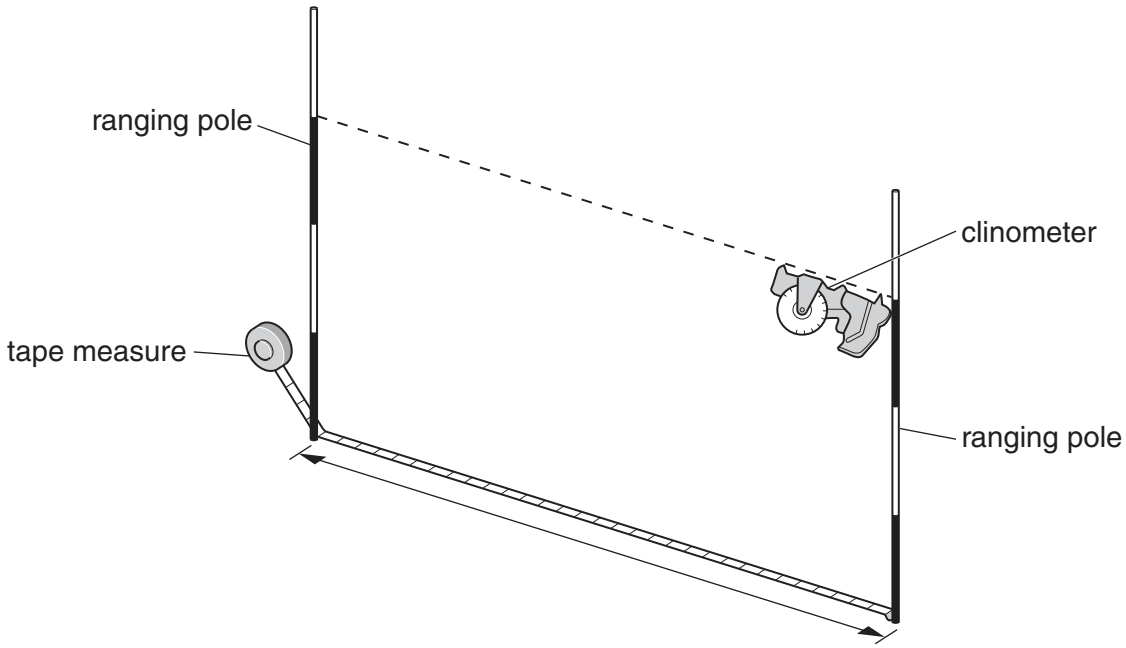

Fig. 10 for Question 7

Measuring equipment

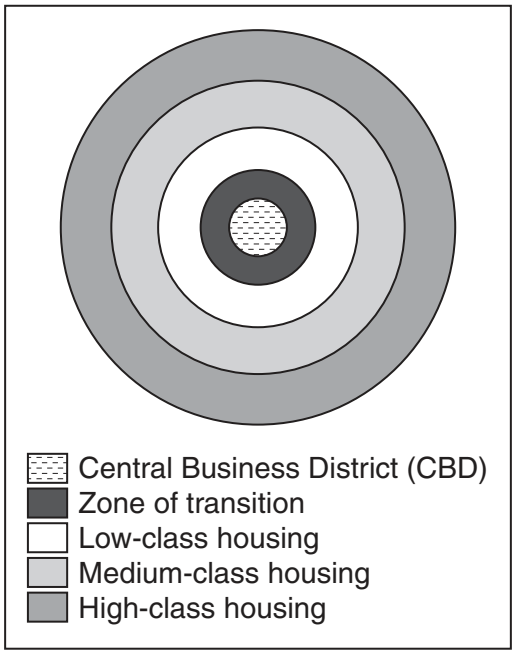

Fig. 13 for Question 8

Textbook model of land use

https://xtremepape.rs/

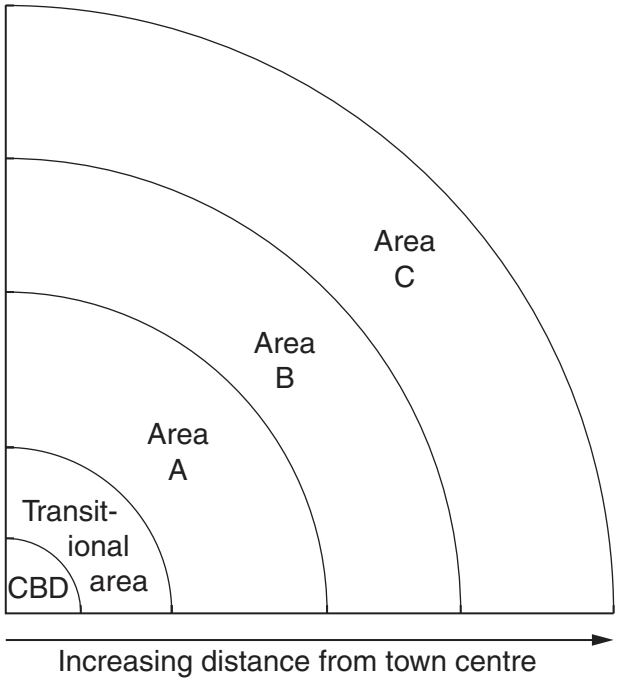

Fig. 14 for Question 8

Different housing areas used in the survey

Key

Area A: terraced houses built around 1900

Area B: semi-detached houses built in the 1930s

Area C: detached houses built since 2000

University of Cambridge International Examinations is part of the Cambridge Assessment Group. Cambridge Assessment is the brand name of University of Cambridge Local Examinations Syndicate (UCLES), which is itself a department of the University of Cambridge.

© UCLES 2012

https://xtremepape.rs/